Name _____ Date _____ Period _____

15.5 Constructions – Inscribed square, triangle and hexagon (G.CO.13)

1.

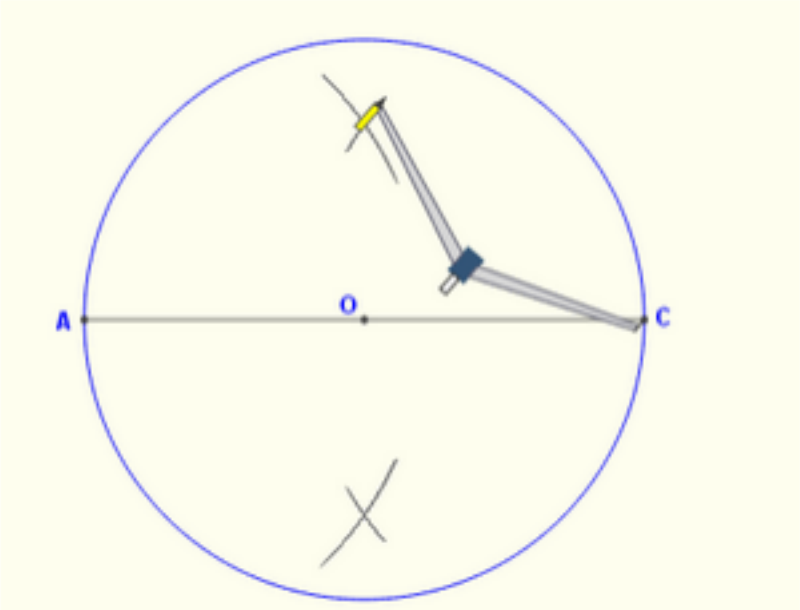

Bryan has started a construction of an inscribed square, but he couldn't remember what came next. Please finish the construction and tell Bryan the steps for completing this construction.

Steps for finishing the construction:

Construct a square inscribed in the following circles.

2.

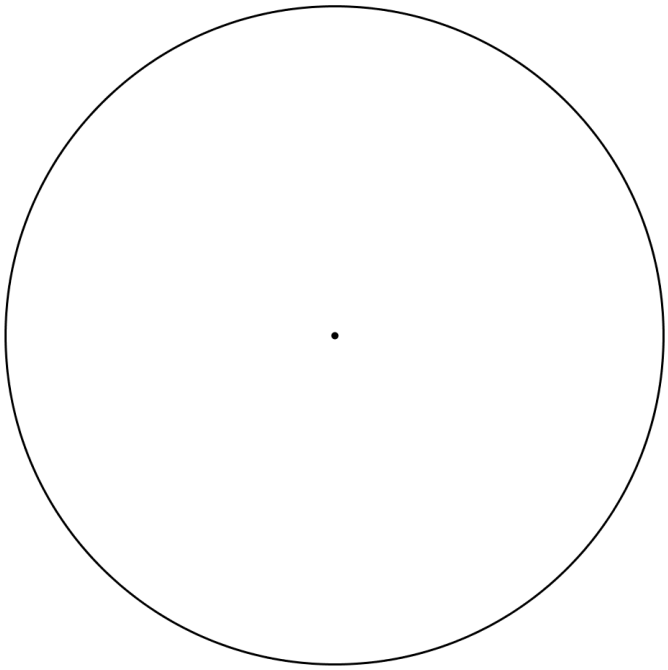

3.

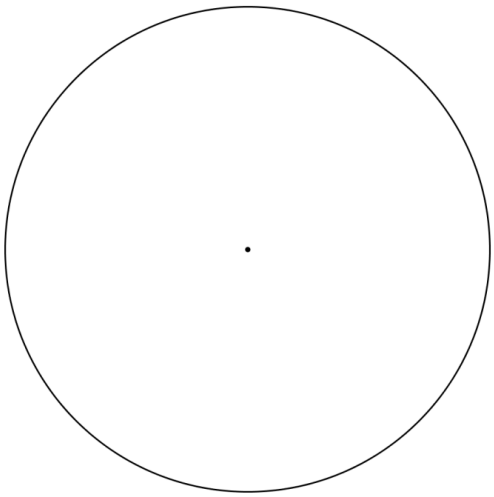

Construct a hexagon inscribed in the following circles.

4.

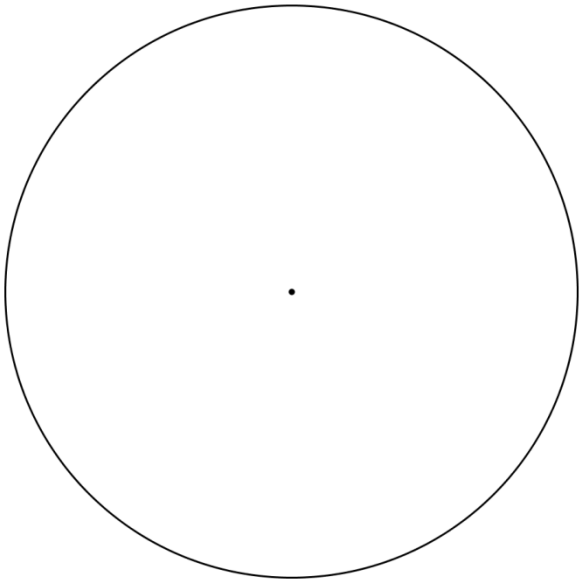

5.

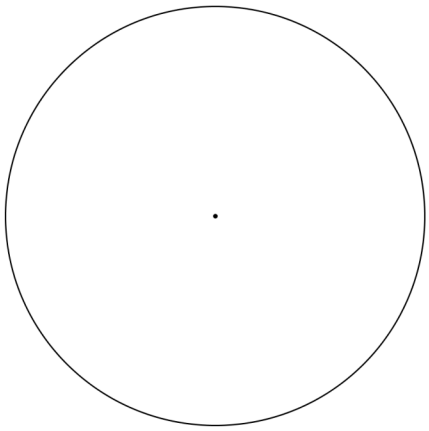

Construct an equilateral triangle inscribed in the following circles.

6.

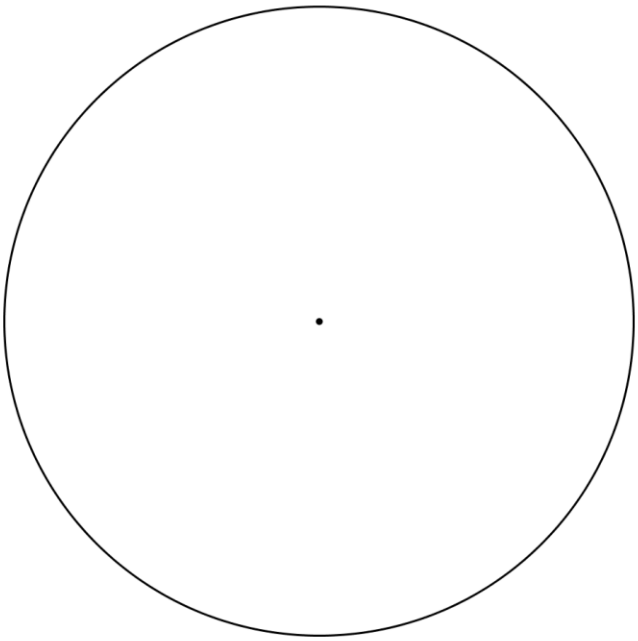

7.

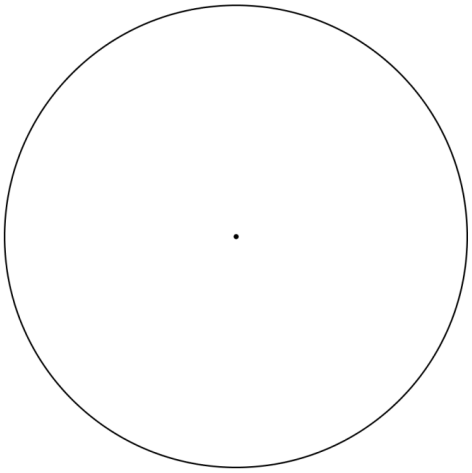